Name: _____

DOMAIN: Guided Practice

For the following questions, write the domain. We will practice a couple with you and the rest are yours to do.

1.

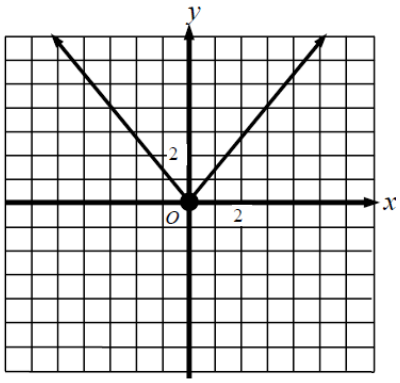

DOMAIN

2.

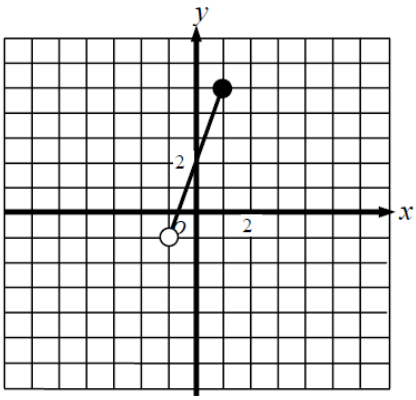

DOMAIN

3.

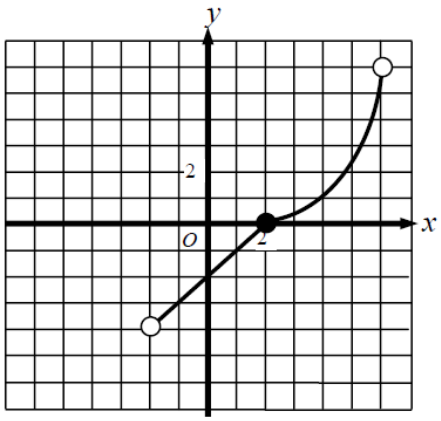

DOMAIN

4.

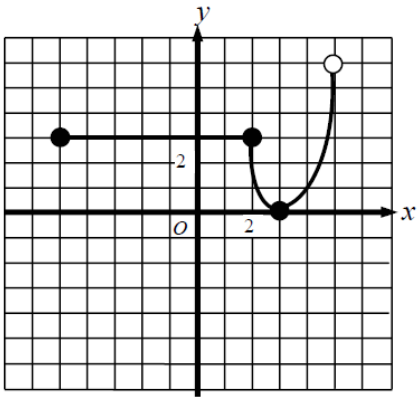

DOMAIN

5.

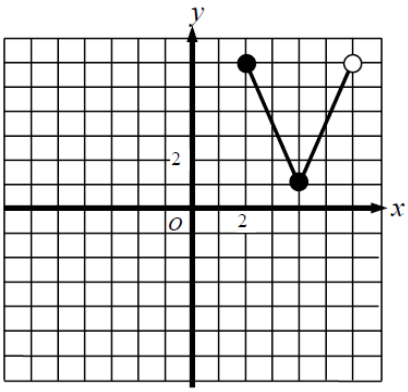

DOMAIN

6.

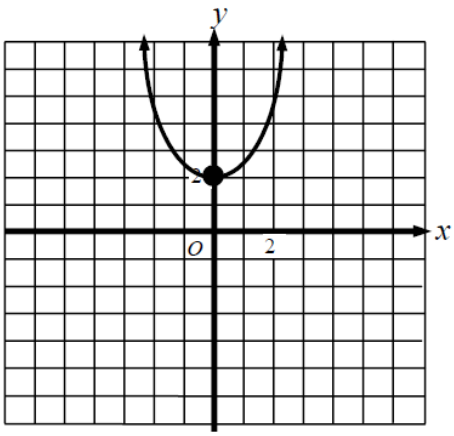

DOMAIN

9.

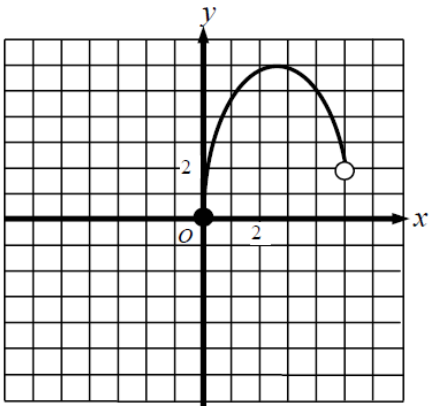

DOMAIN

8.

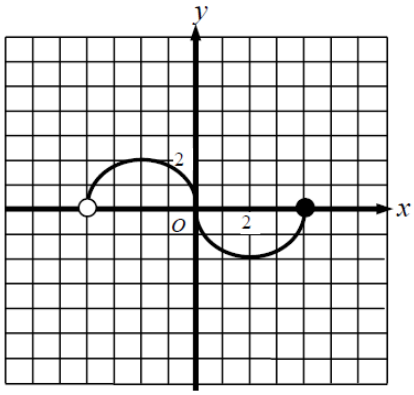

DOMAIN

Name: _____

RANGE: Guided Practice

For the following questions, write the range. We will practice a couple with you and the rest are yours to do.

1.

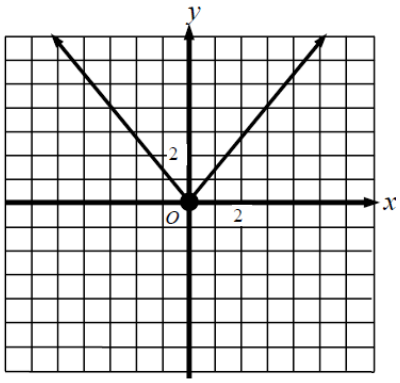

RANGE

2.

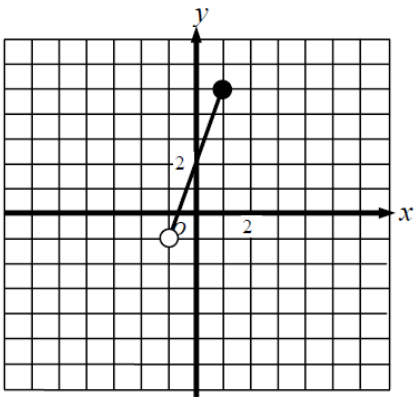

RANGE

3.

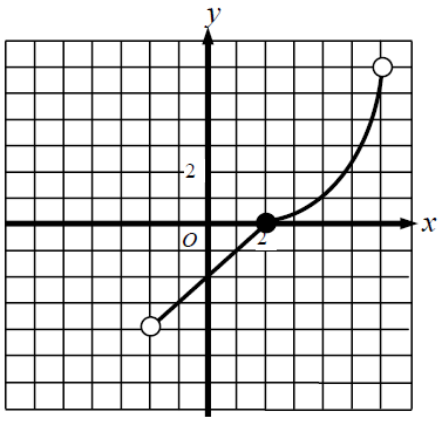

RANGE

4.

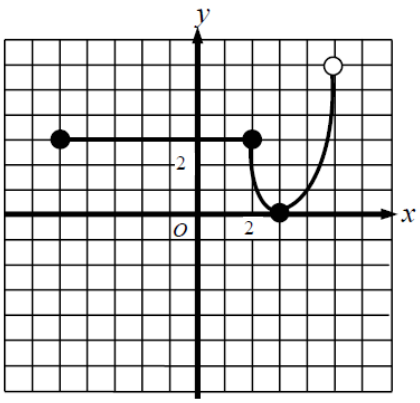

RANGE

5.

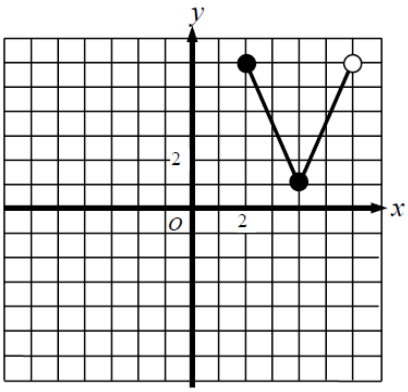

RANGE

6.

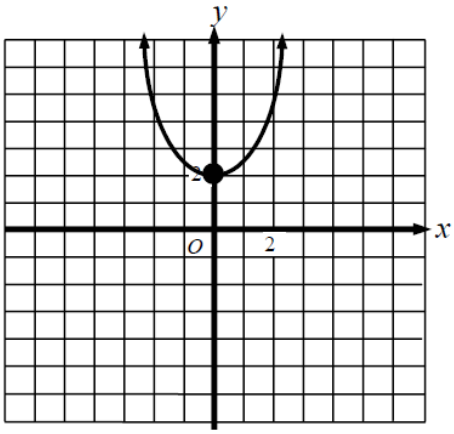

RANGE

9.

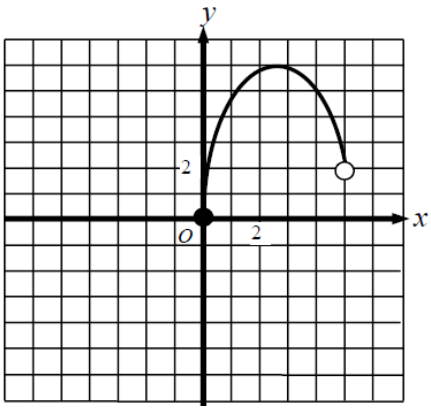

RANGE

8.

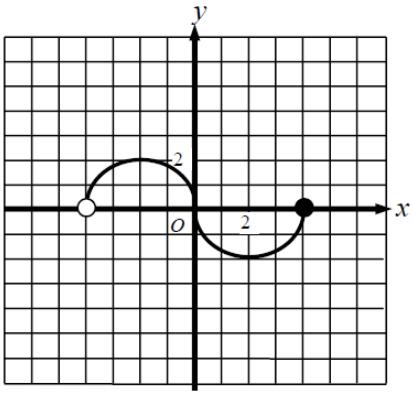

RANGE